Name_____ Date_____

Missing Numbers — Count in twos

What are the missing numbers in the grid?
Write the numbers that correspond to the shapes.

0	2	4	▭	8	○	12
☆	16	☾	20	22	24	▱
28	⌓	32	34	□	38	40
42	♡	46	✵	50	52	⏢
56	58	△	62	64	⬠	68

⏢	✵	▭	⌓
♡	☾	□	▱
☆	○	⬠	△